Name:_____ Section:_____

Heat Transfer – Conduction, Convection, Radiation

Directions: List the type(s) of heat transfer represented by the visuals and explain your reasoning. For number seven, come up with your own visual, along with the type(s) of heat transfer, and your reasoning.

Visual	Type(s)	Reasoning
1. 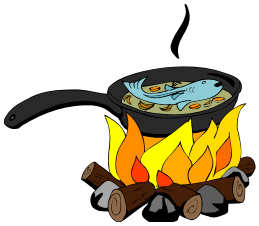		
2. 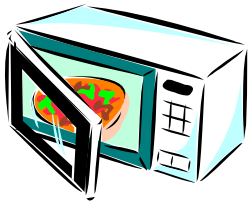		
3. 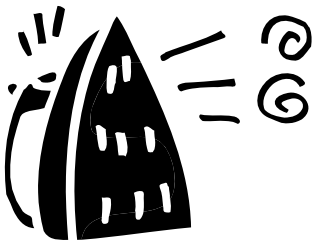		

4. 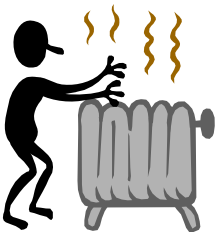		
5. 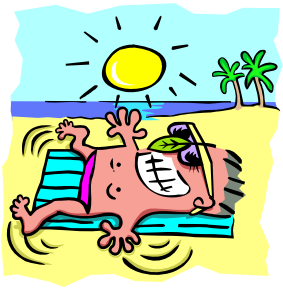		
6. 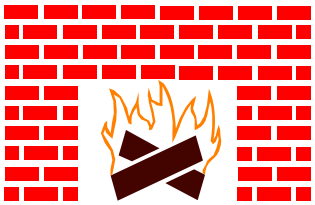		
7.		